Name:_____

For each box, count the number of pictures. Circle the correct number for the box.

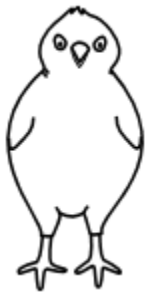	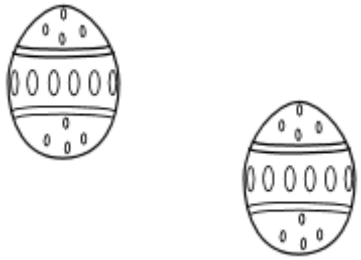	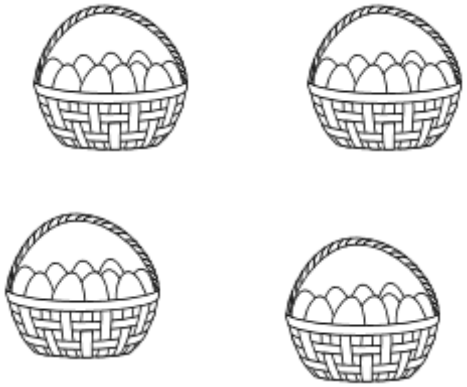
1 2 3	2 1 0	3 4 5
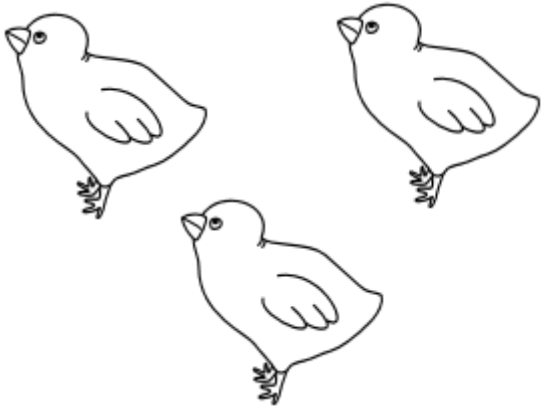	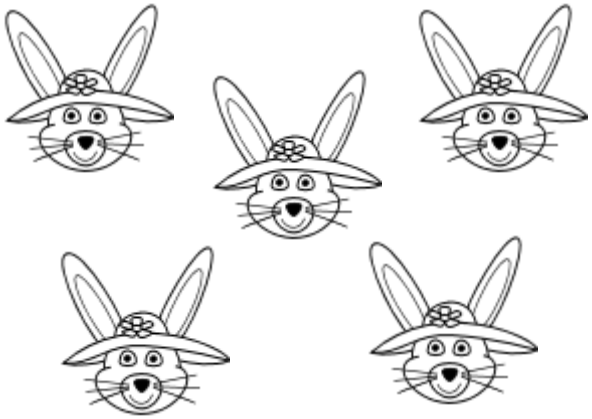	
3 2 1	5 4 3	0 1 2

Copyright 2009 © www.lilbunnyhops.com