Name:_____

For each box, count the number of pictures. Circle the correct number for the box.

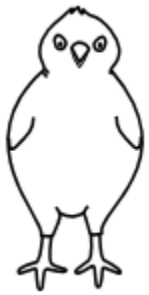	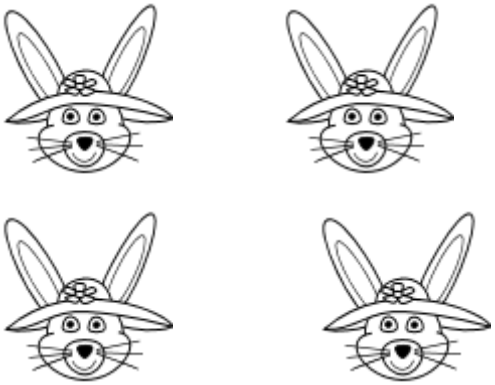	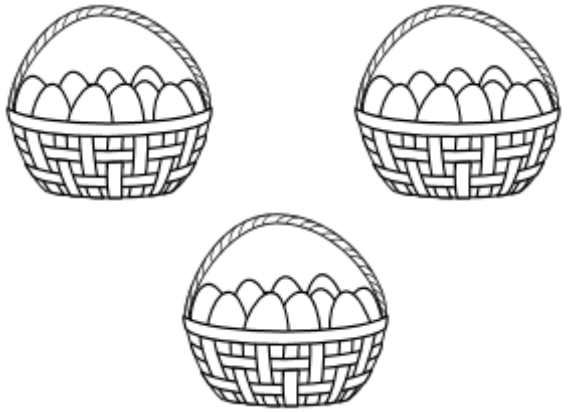
1 2 3	2 3 4	3 4 5
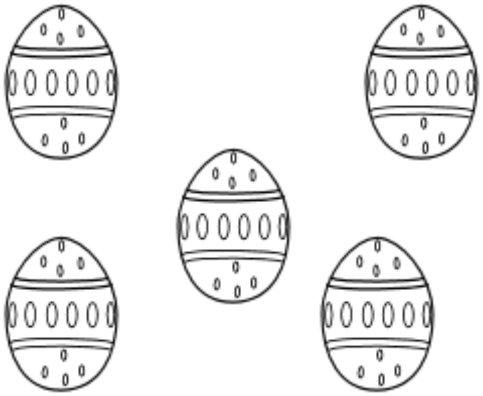	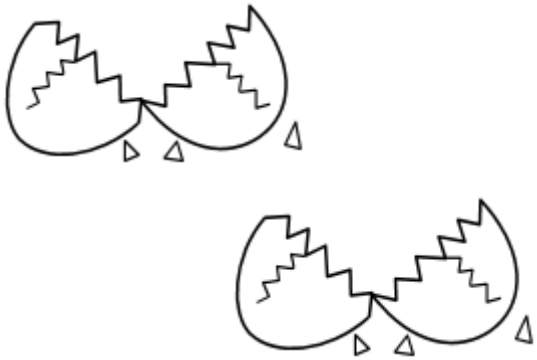	
4 5 6	2 1 0	0 1 2

Copyright 2009 © www.lilbunnyhops.com