Name:_____

For each box, count the number of pictures. Circle the correct number for the box.

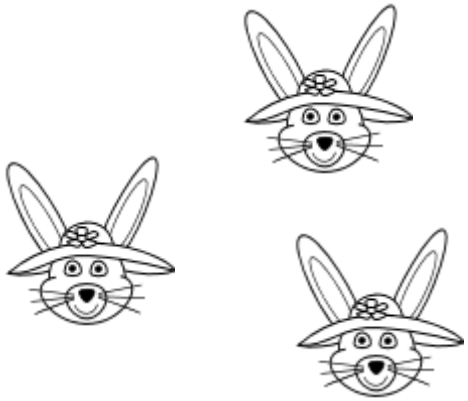	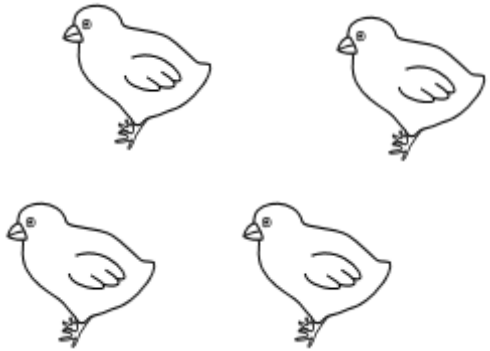	
1 2 3	3 4 5	0 1 2
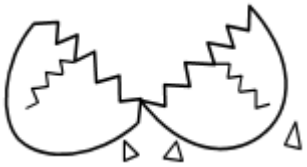	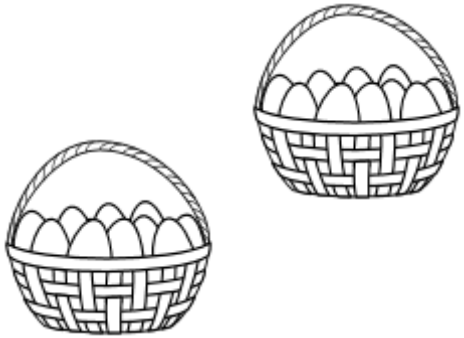	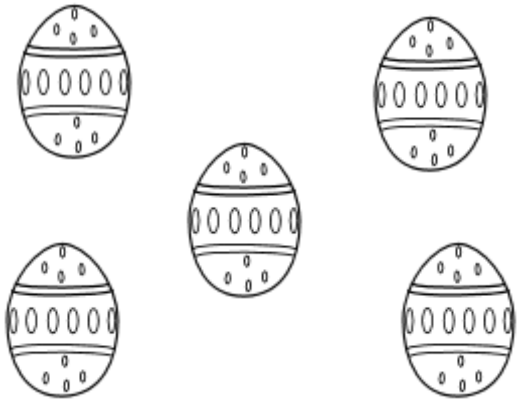
2 1 0	2 3 4	6 5 4

Copyright 2009 © www.lilbunnyhops.com