Name:_____

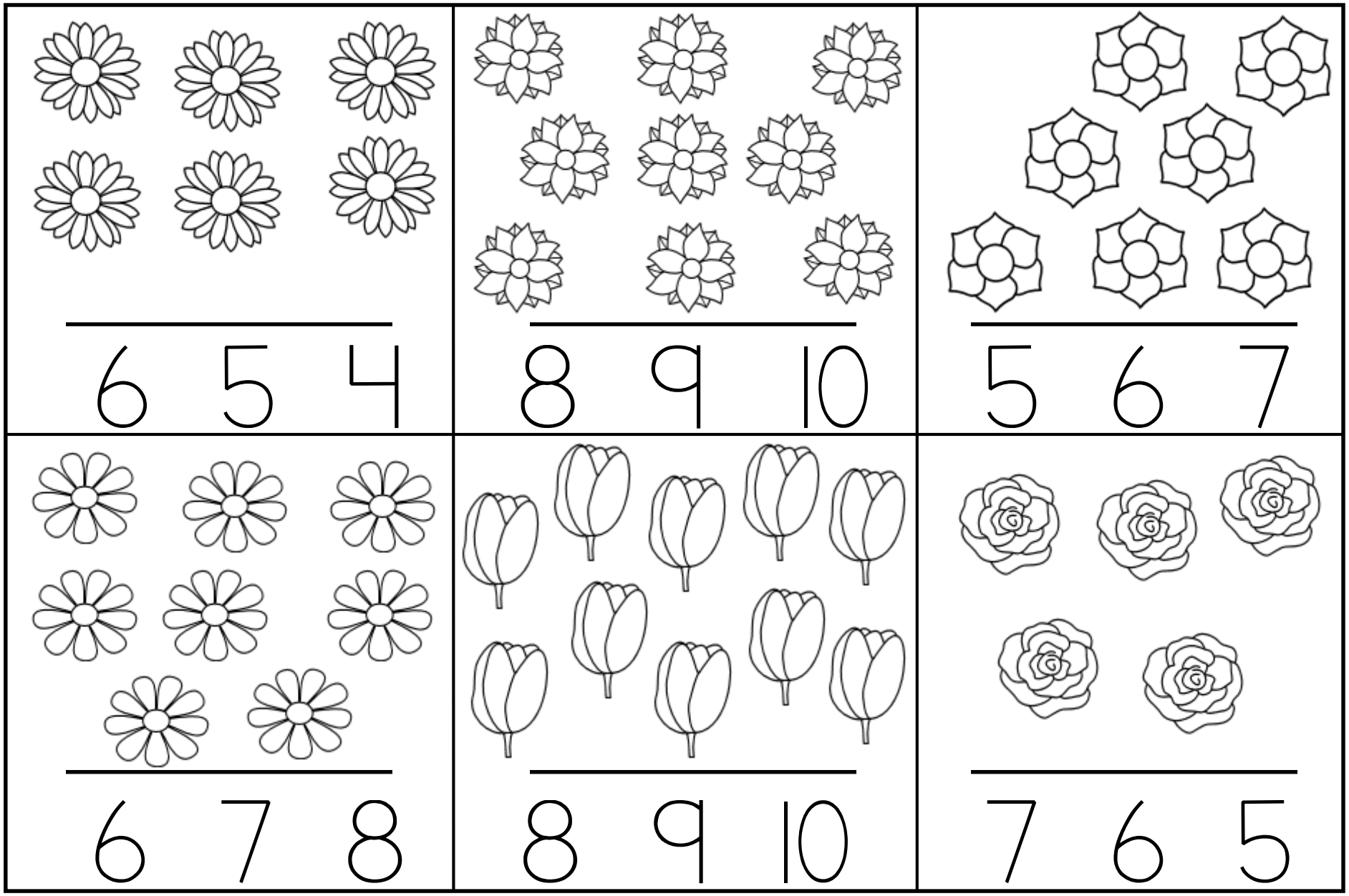

For each box, count the number of pictures. Circle the correct number for the box.

Copyright 2009 © www.lilbunnyhops.com