Name:_____

For each box, count the number of pictures. Circle the correct number for the box.

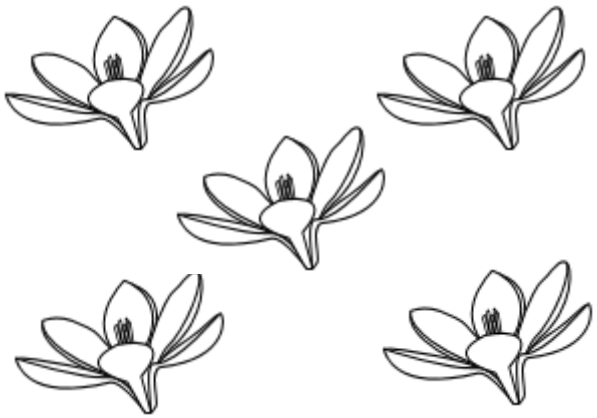

5 6 7

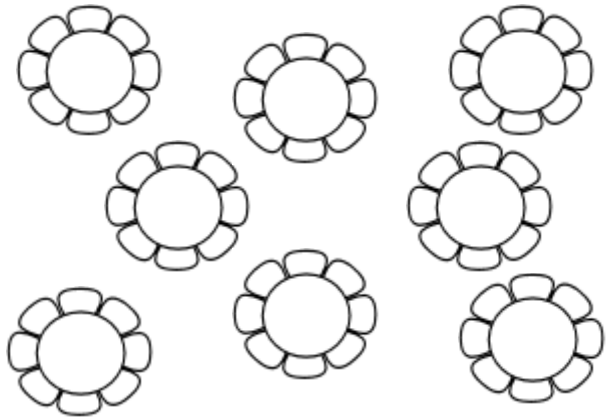

10 9 8

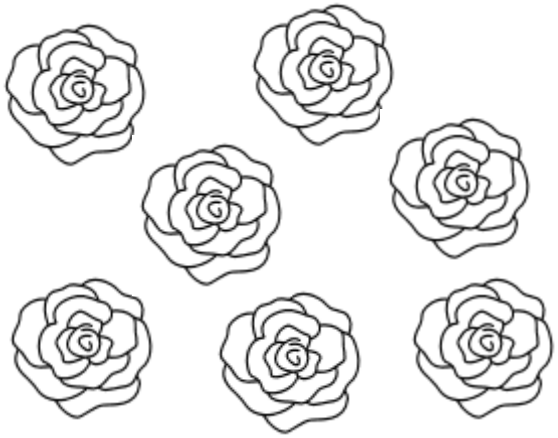

5 6 7

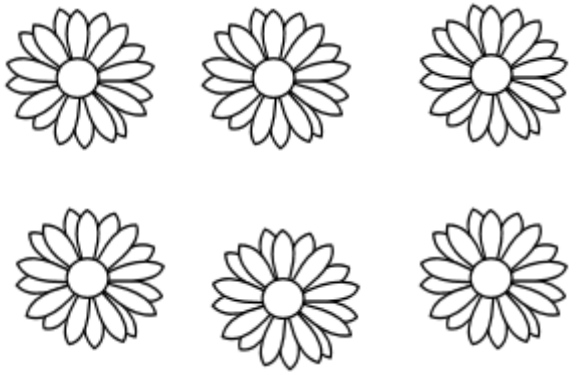

7 6 5

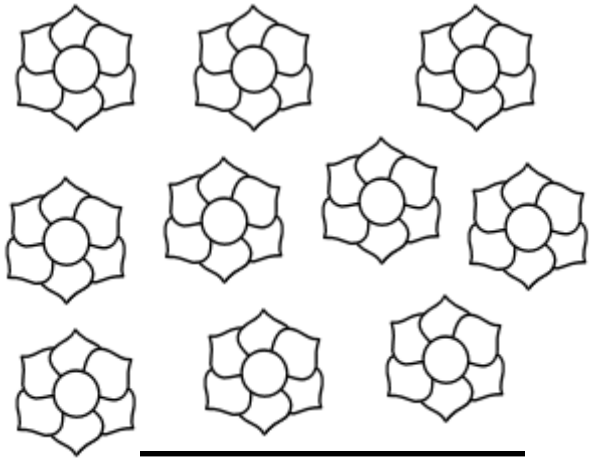

8 9 10

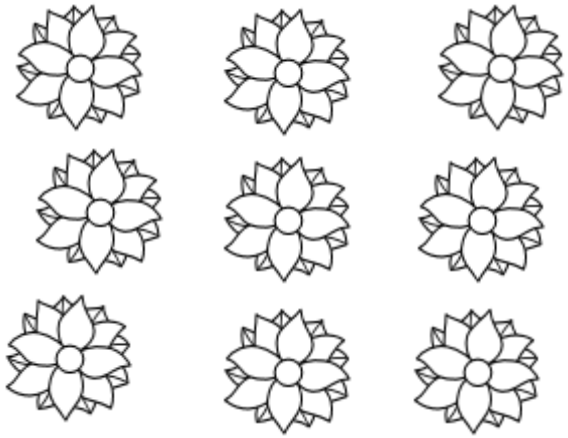

7 8 9

**Copyright 2009 © www.lilbunnyhops.com**