Name_____

For each box, count the number of pictures. Circle the correct number for the box.

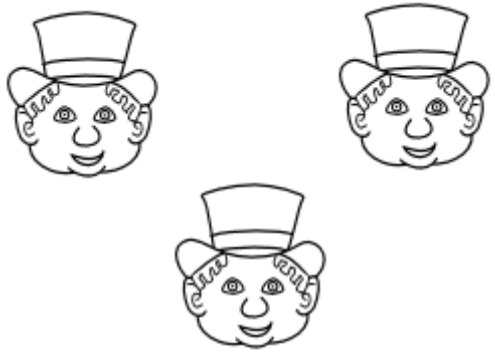	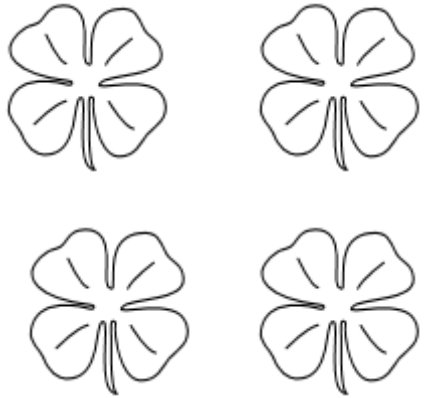	
1 2 3	5 4 3	0 1 2
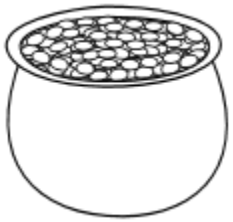	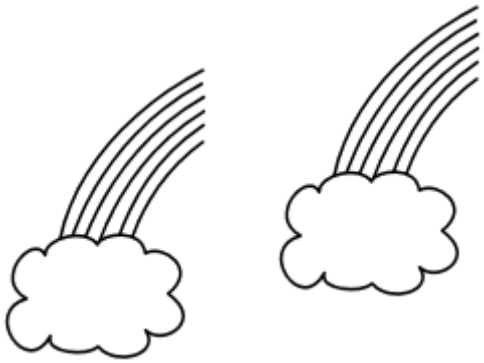	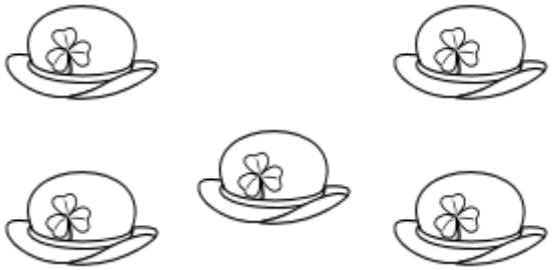
2 1 0	4 3 2	3 4 5

Copyright 2009 © www.lilbunnyhops.com