Name_____

For each box, count the number of pictures. Circle the correct number for the box.

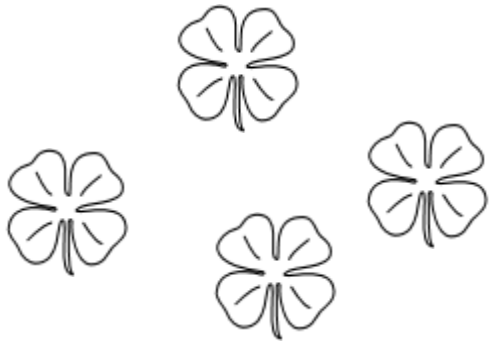	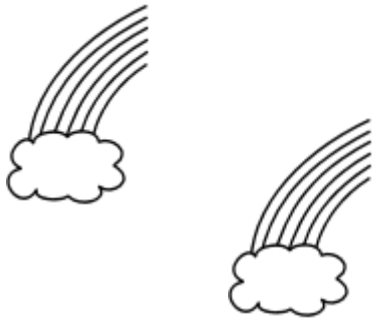	
3 4 5	4 3 2	2 1 0
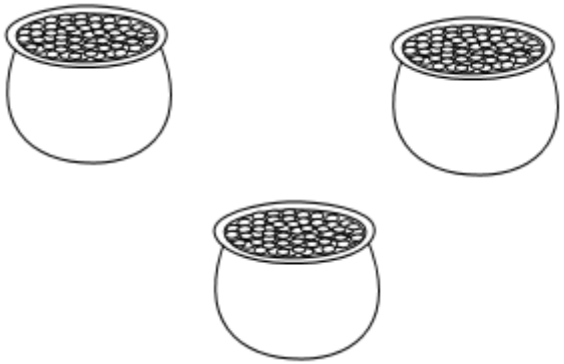	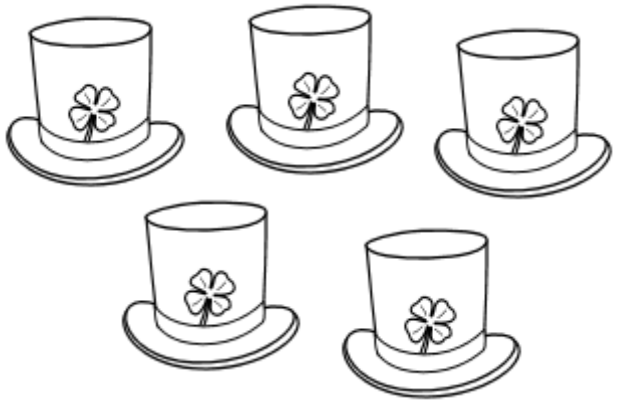	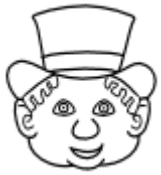
3 2 1	4 5 6	1 2 3

Copyright 2009 © www.lilbunnyhops.com