Name_____

For each box, count the number of pictures. Circle the correct number for the box.

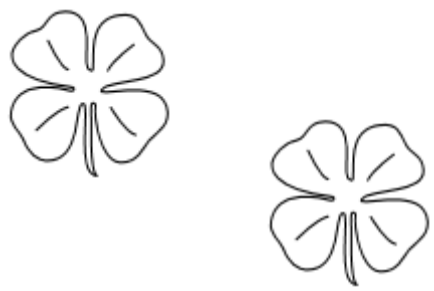	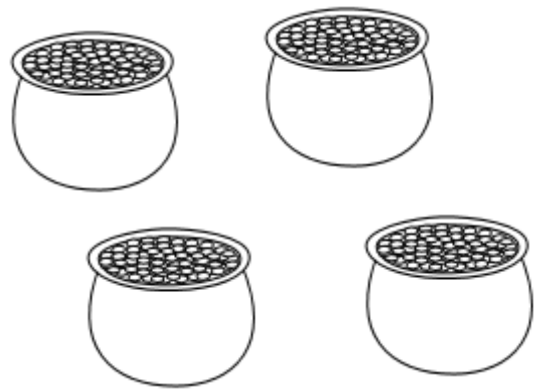	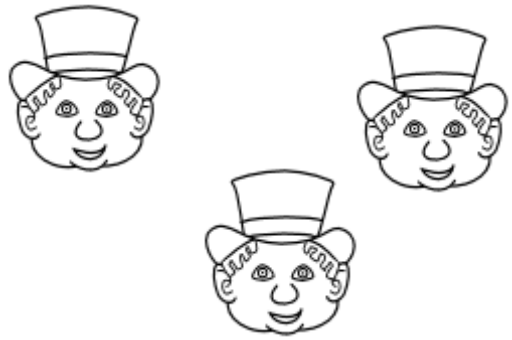
1 2 3	2 3 4	3 4 5
	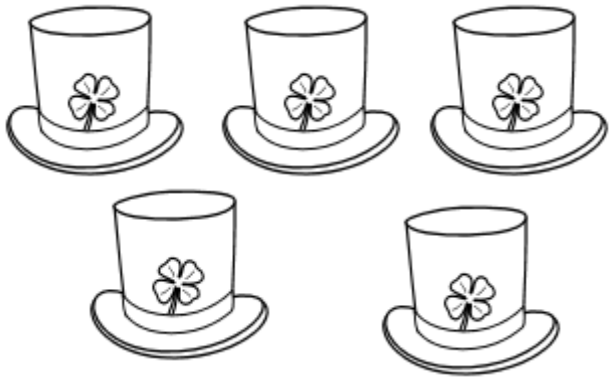	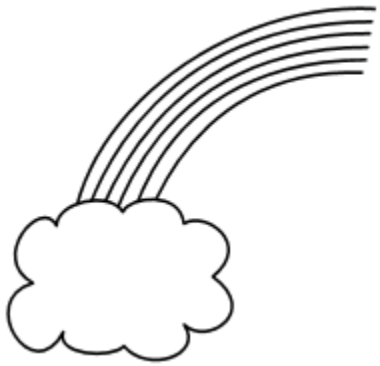
0 1 2	5 4 3	0 1 2

Copyright 2009 © www.lilbunnyhops.com