Name_____

For each box, count the number of pictures. Circle the correct number for the box.

5 6 7	9 10 11	6 7 8
7 8 9	8 9 10	5 6 7

Copyright 2009 © www.lilbunnyhops.com