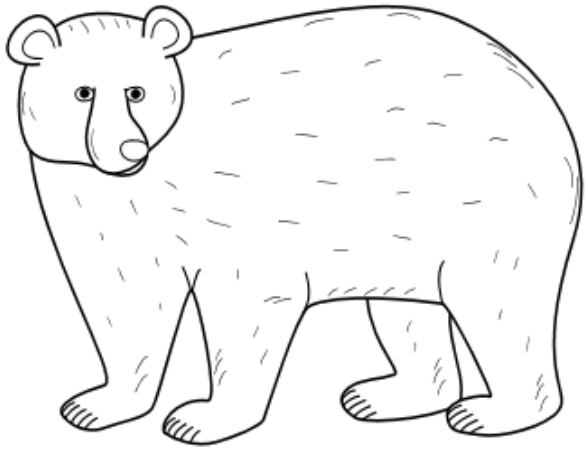

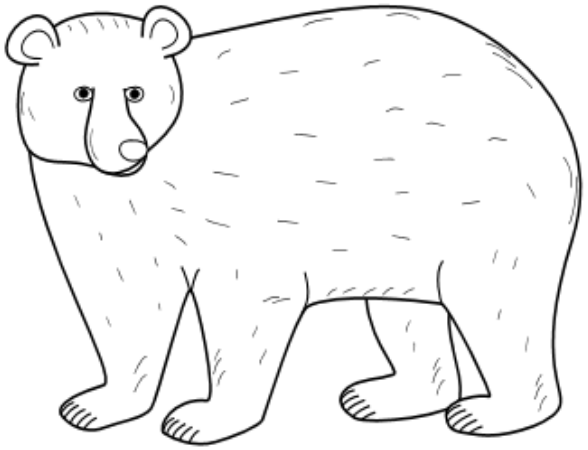

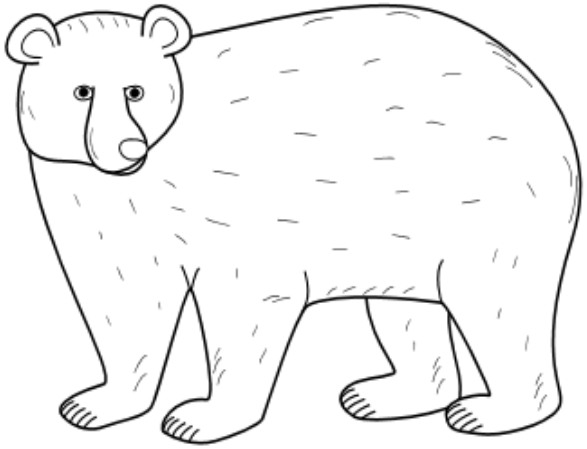

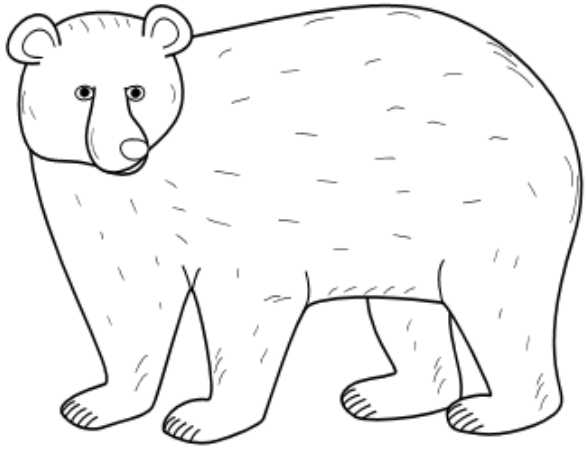

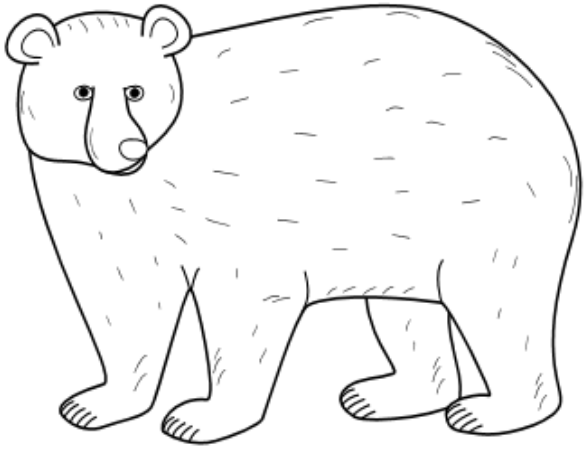

Count the number of pictures. Write the number on the line below.

bears

How many pictures did you count? _____

Copyright 2008 © www.lilbunnyhops.com